*7.

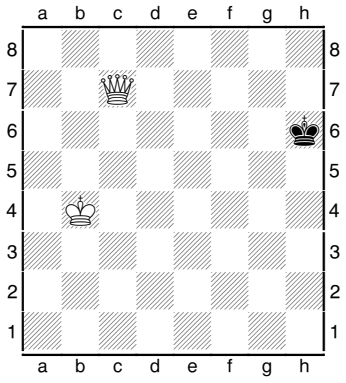

MAT AVEC LA DAME*

Dans tous les diagrammes, trouve le meilleur coup pour les blancs.

1_____

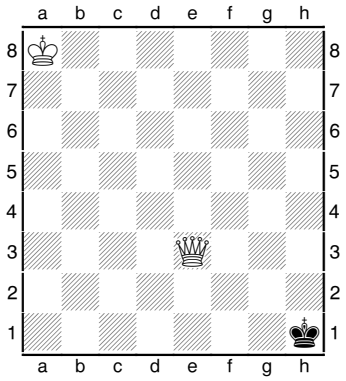

2_____

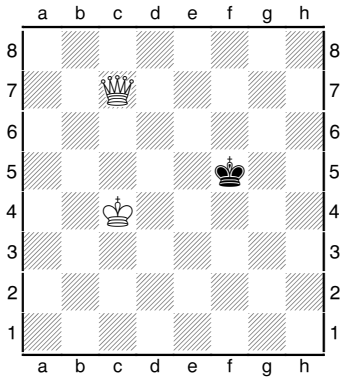

3_____

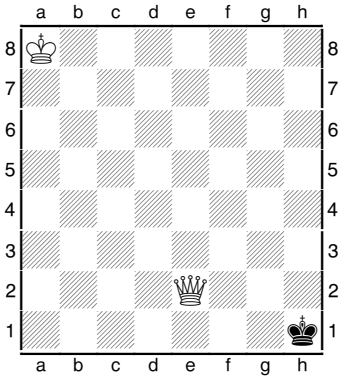

4_____

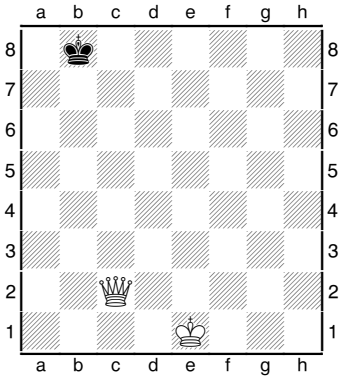

5_____

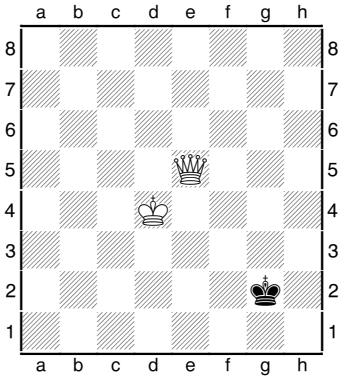

6_____

NOM :_____